1. Vystříhni Karkulku a nalep ji **vlevo** od stromu
2. Vystříhni košíček a nalep ho **pod** Karkulku
3. Vystříhni vlka a nalep ho **nad** chaloupku
4. Vystříhni babičku a nalep ji **před** chaloupku

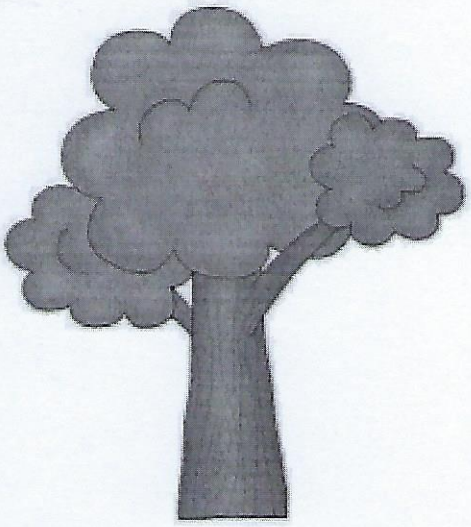

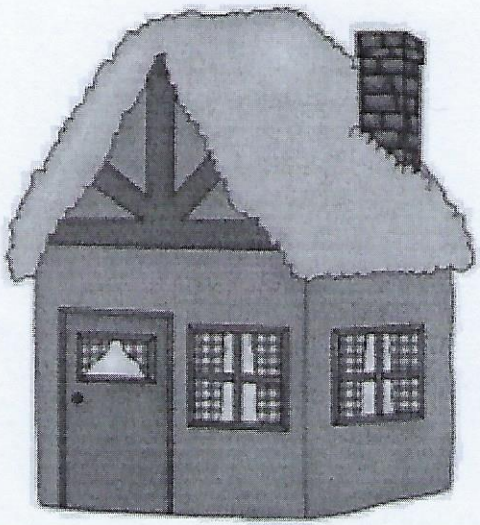

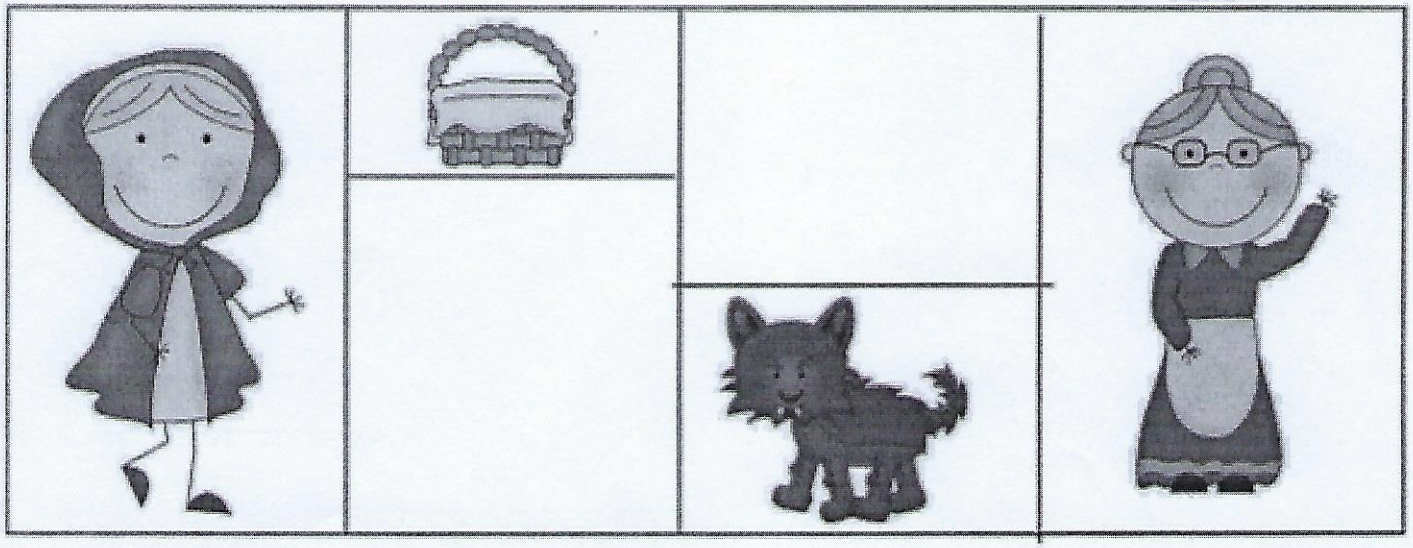

Zakroužkuj obrázek který má stejnou velikost.

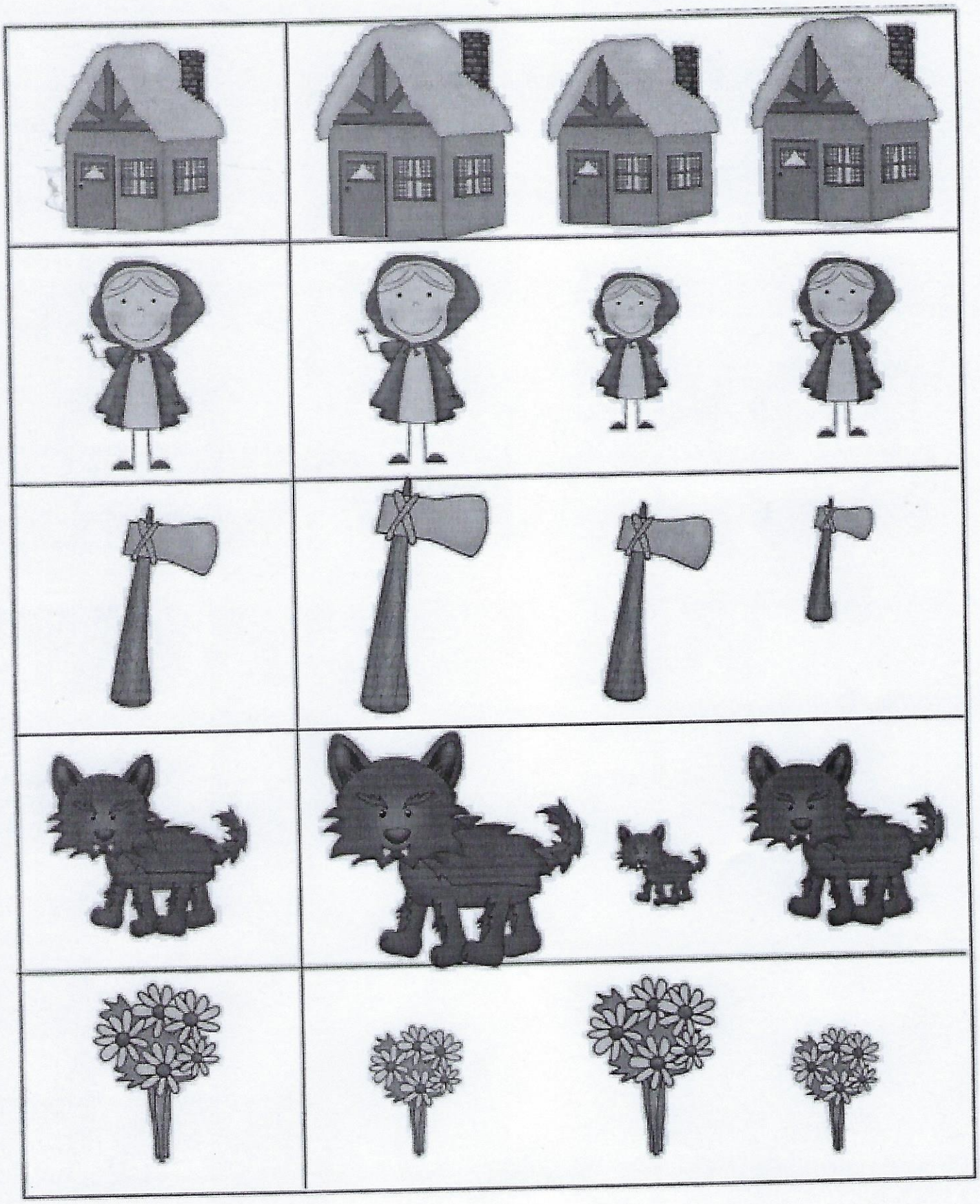

Zjisti jaký obrázek do řady nepatří

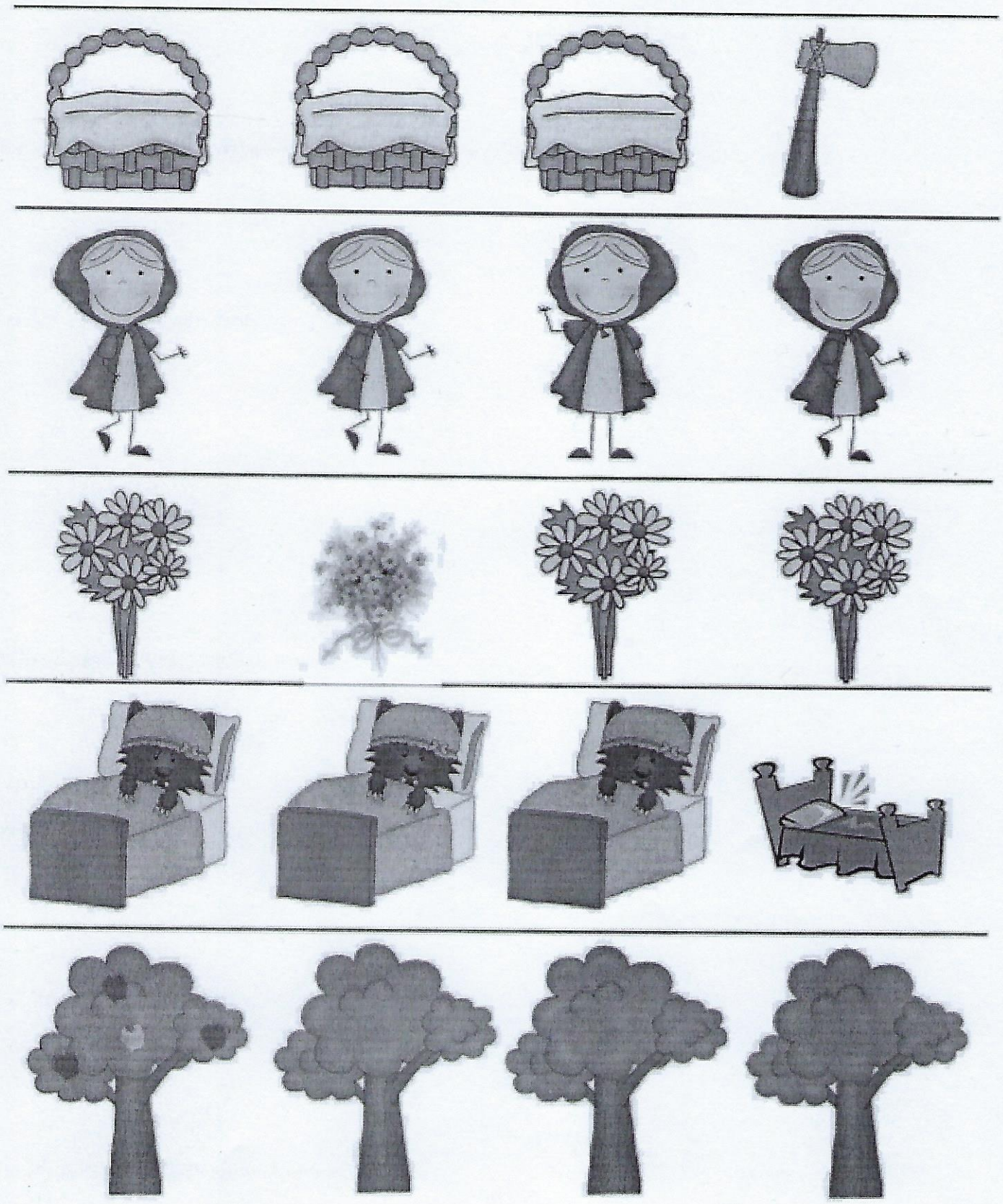

Spoj tečky

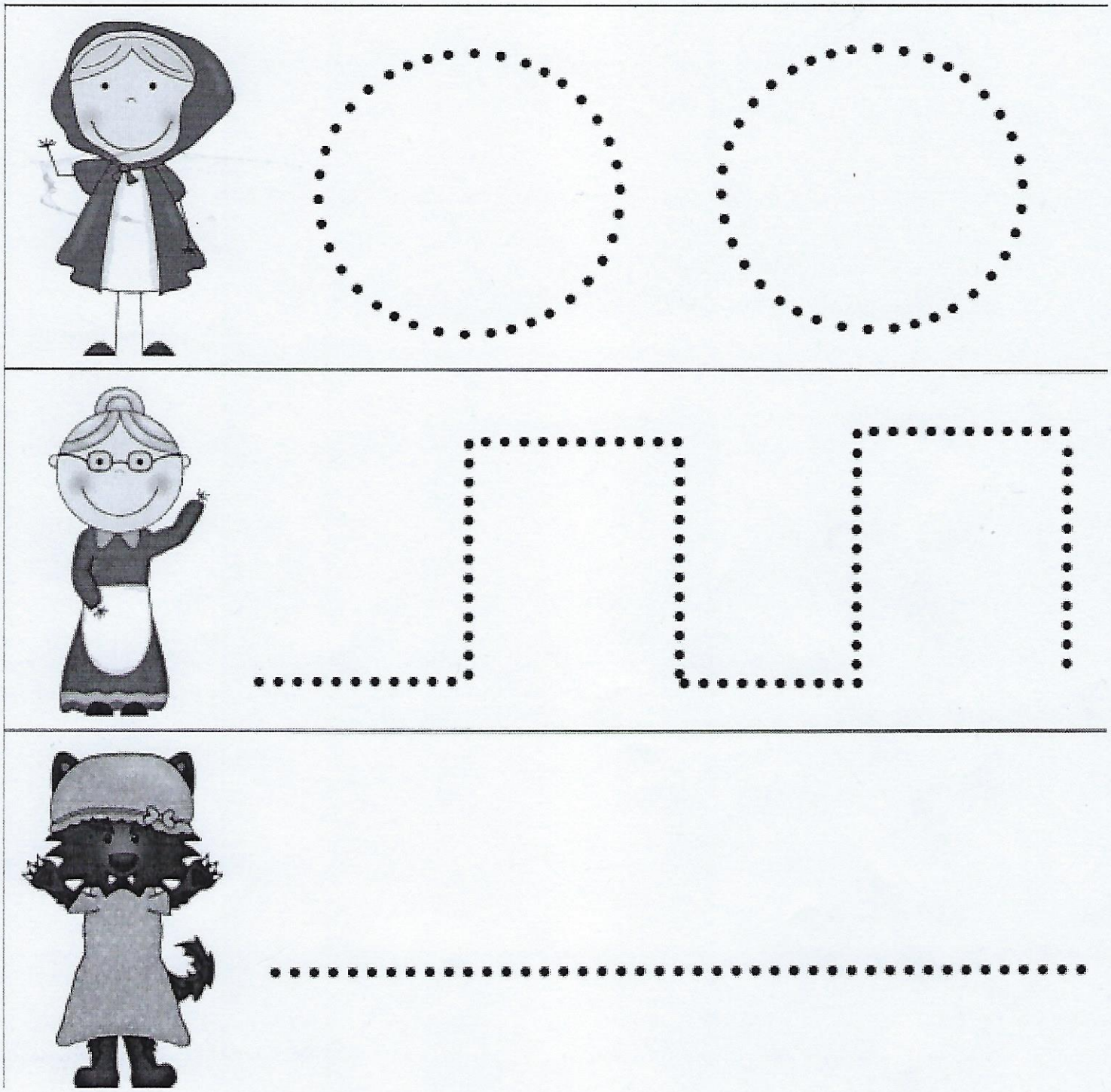

Nauč se text básně

Šašek

Když se tahá za šňůru,

skáče šašek nahoru.

Vyhazuje rukama,

vyhazuje nohama.

Potom jede na koni,

nakonec se ukloní.

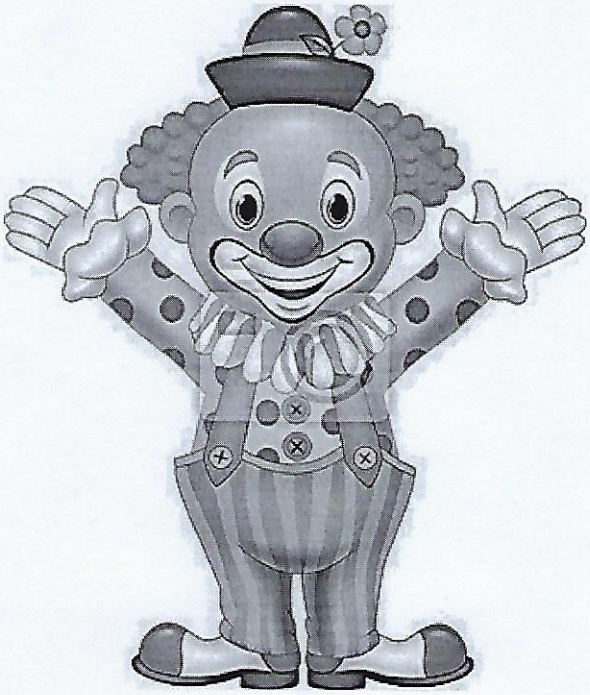

Dokresli obrázky.

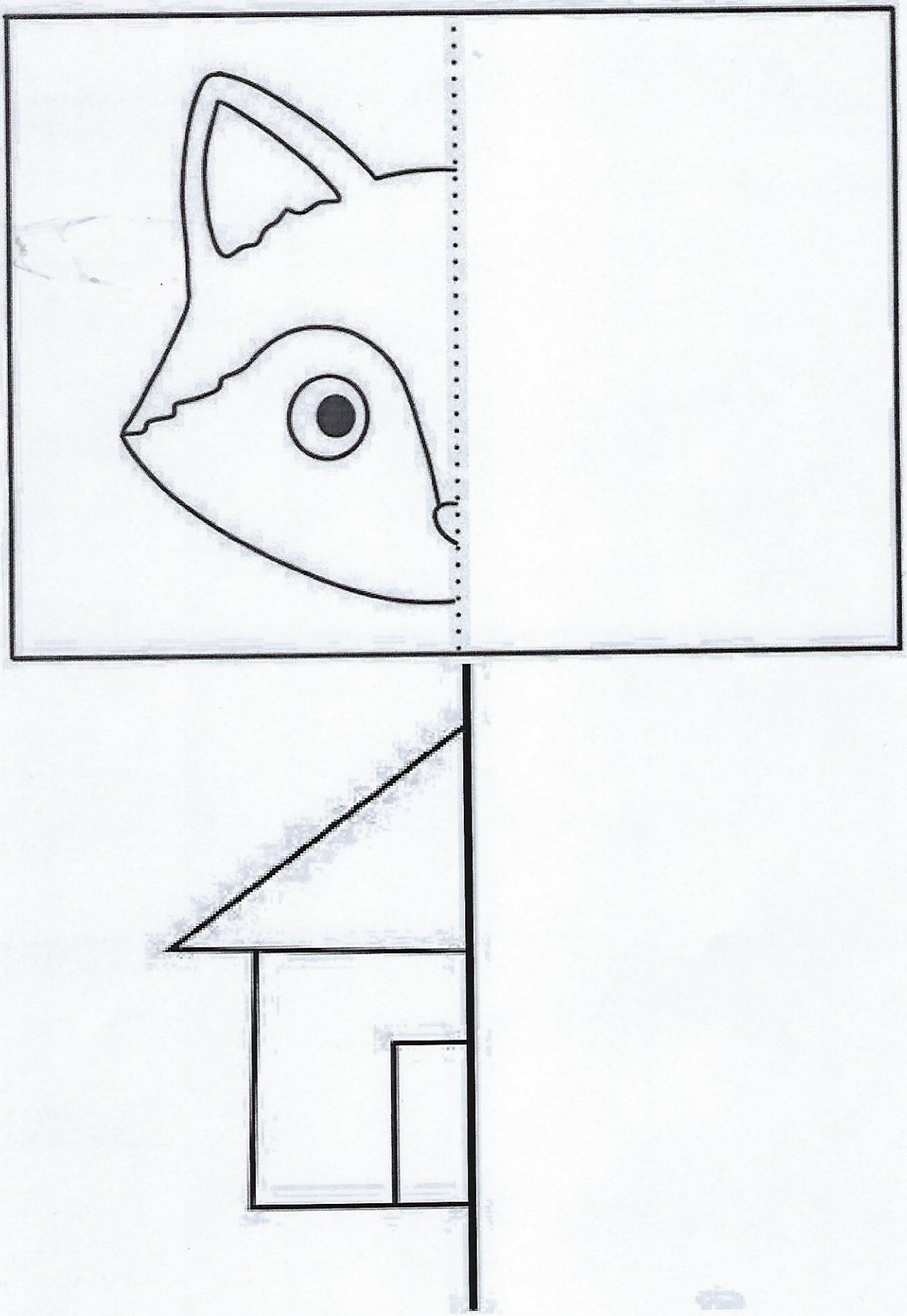

Napodob Karkulku

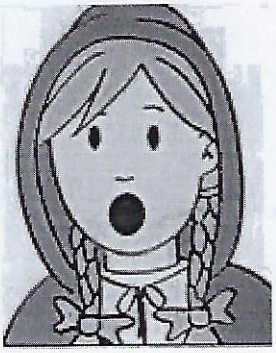

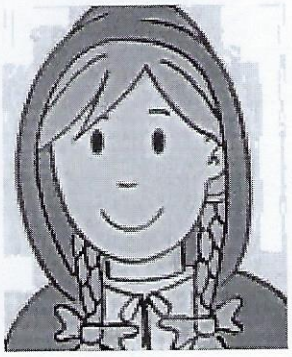

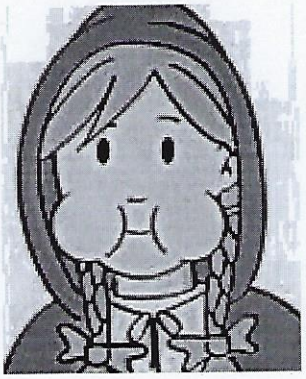

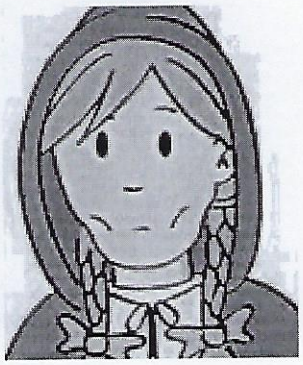

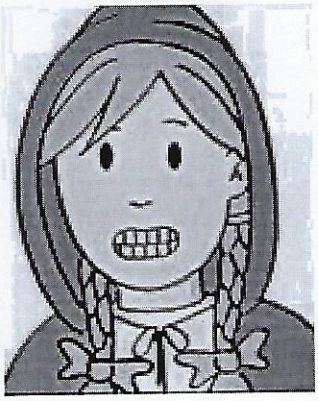

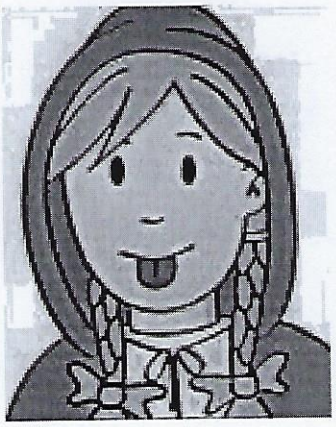

Spočítej příklady

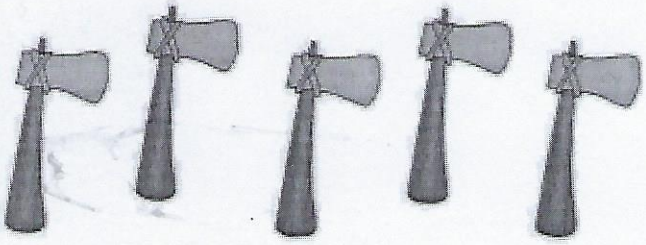

5 - 3 = ☐

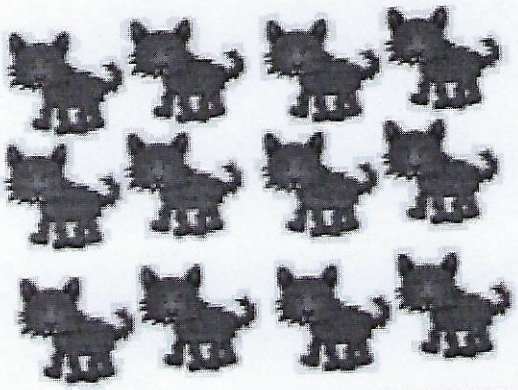

12 - 5 = ☐

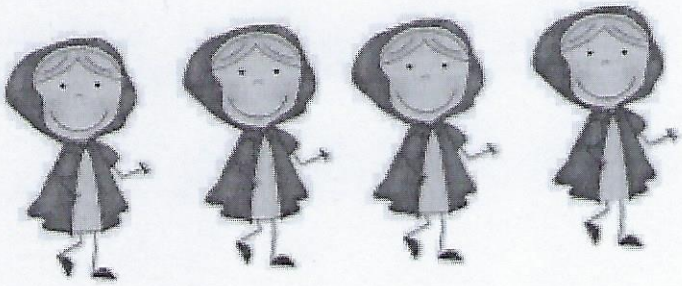

4 - 1 = ☐

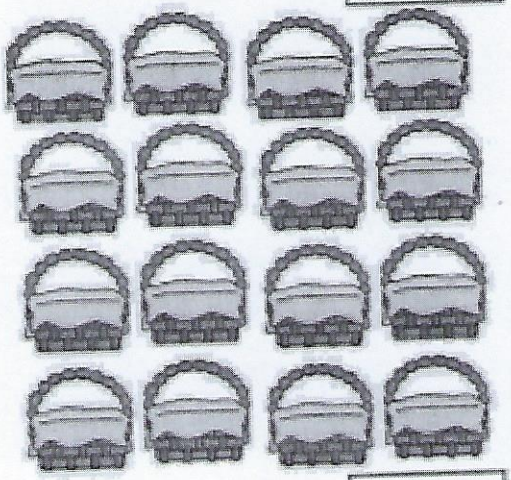

16 - 6 = ☐

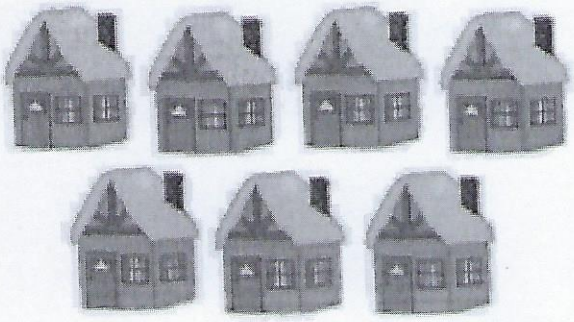

7 - 4 = ☐

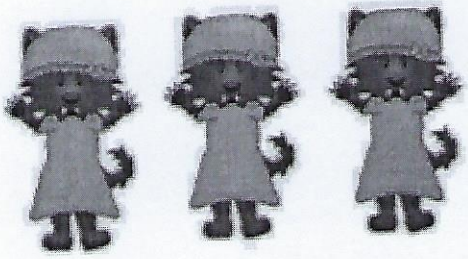

3 - 0 = ☐

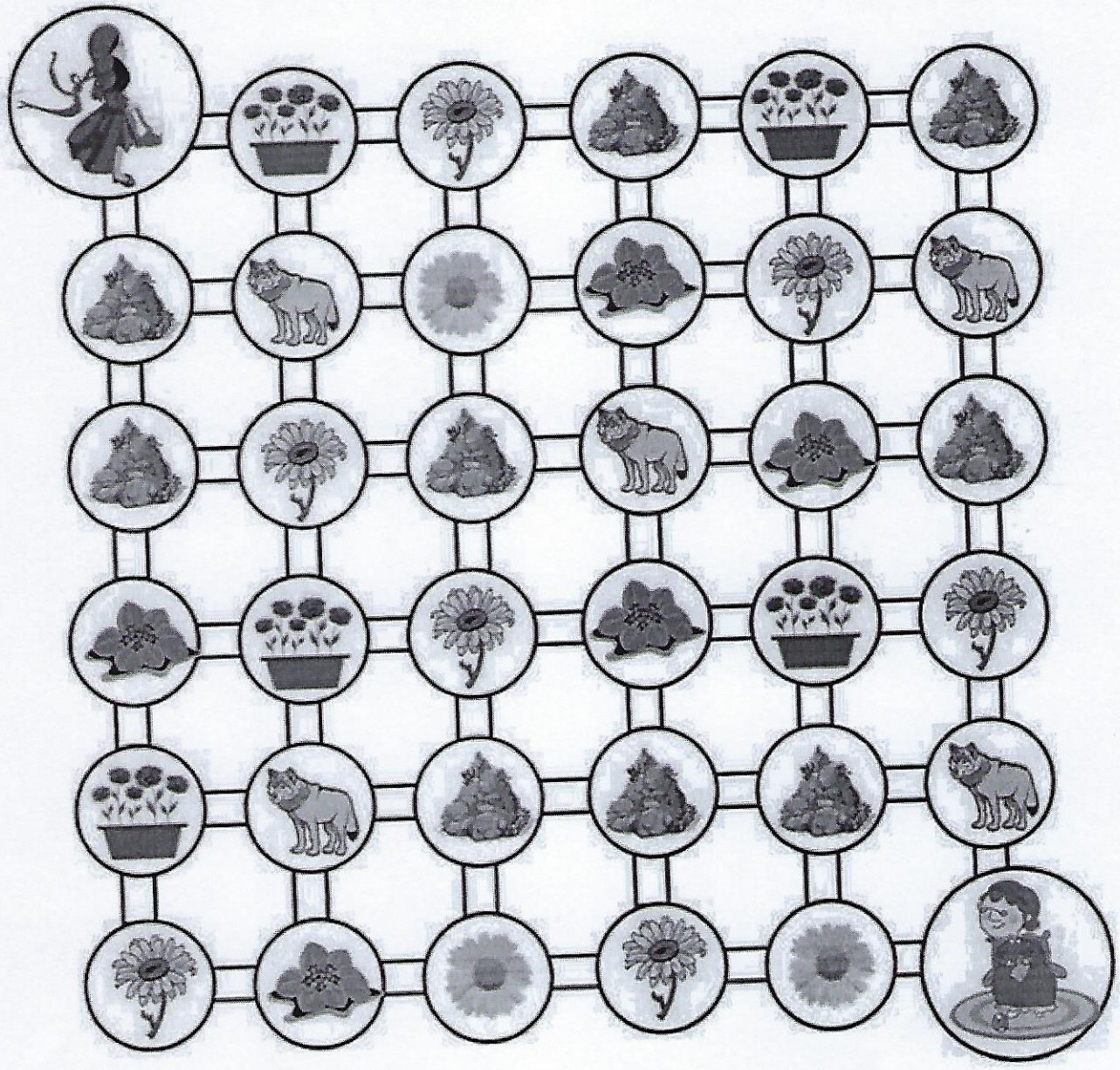

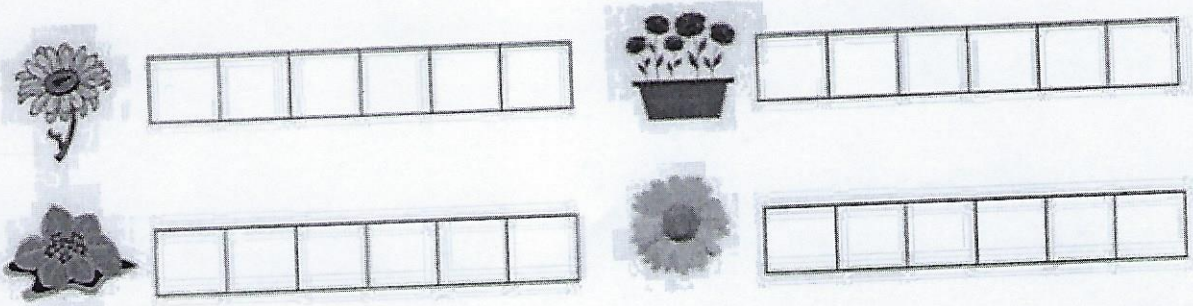

Karkulka jde na návštěvu k babičce. Smí jít jen po cestičce a nesmí narazit na vlka a ani na skálu. Spočítáš, kolik květin cestou natrhala?